NID 2025 paper

Q1. Rajiv and Sandip share a wall. there's a neem tree in Rajiv's garden which also provides shade in Sandip's garden. however, when the leaves shed in his garden, Sandip feels burdened to clean them up. They get into an argument when Sandip tells Rajiv to cut the tree. Provide solutions in the boxes and explain them in two lines.

Q2A) Imagine you are crow watching a juice shop. Draw what you see and add as many elements as you want.

B) Make a poster as a crow demanding your rights for juice.

Q3)

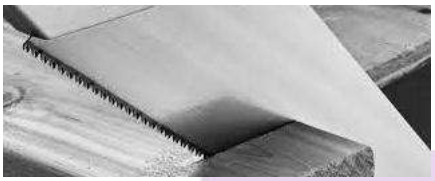

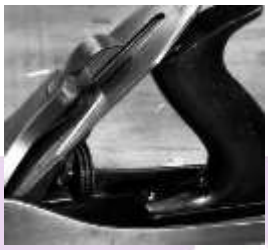

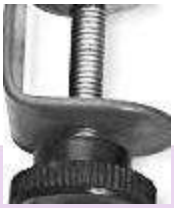

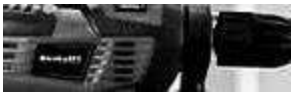

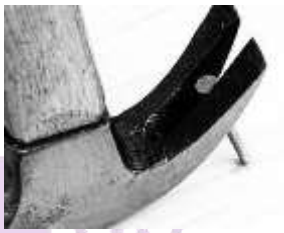

A) 5 zoomed in carpentry tools are given, sketch them in proportion to human hands.

Urmi's Art Forum

B) Choose one of those zoomed in drawings and interpret them as another object.

Urmi's Art Forum

Q4.

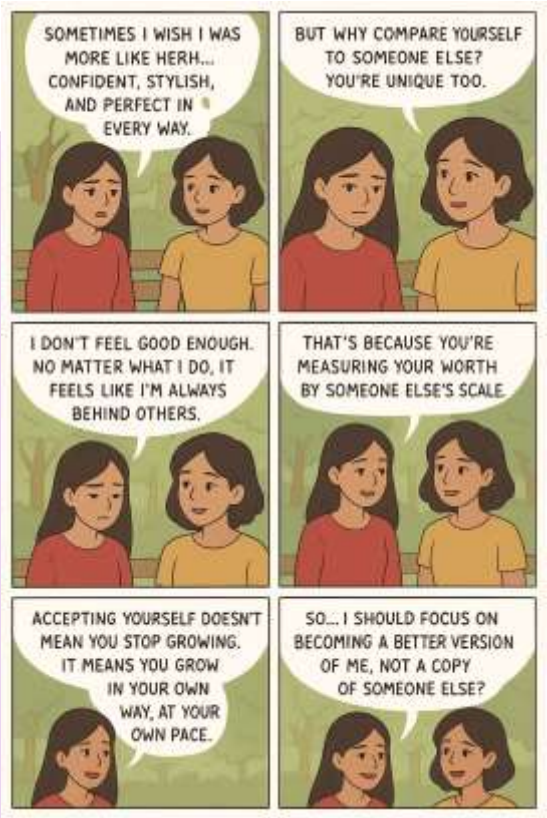

Design a game based on this theme and write 6 points (rules, steps etc.)